Name _____ Class _____ Date _____

Kinds of Waves

Enrichment Activity

Skills: *identifying, classifying*

Decide whether each picture below shows energy transfer by a transverse wave or by a longitudinal wave. Write your answers in the spaces provided.

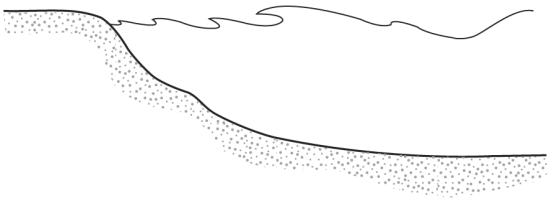

1. _____

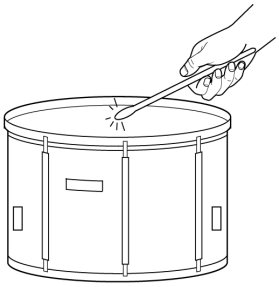

2. _____

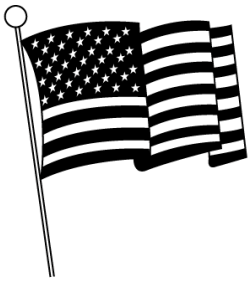

3. _____

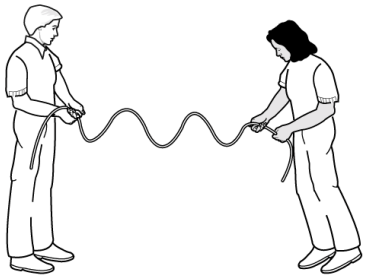

4. _____

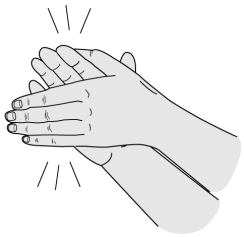

5. _____

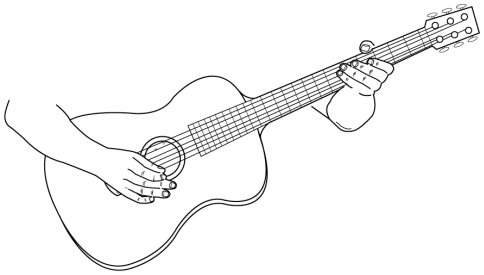

6. _____

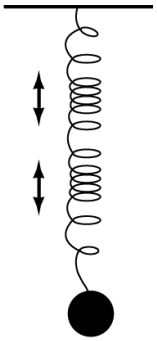

7. _____

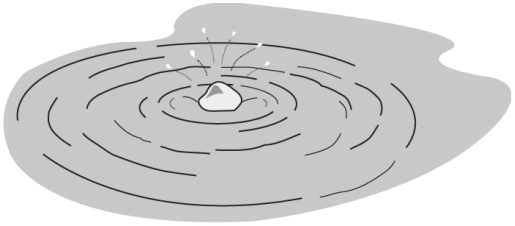

8. _____

(c) by Pearson Education, Inc./Globe Fearon/Pearson Learning Group. All rights reserved.